Secretaria de Educação
Avenida Prefeito Valdirio Prisco, 193
Jardim Itacolomy
sec@ribeiraopires.sp.gov.br
(11) 4828-9600/ 4825-9270

ESCOLA MUNICIPAL MARIA SIQUEIRA DE PAULA		
Nomedo aluno:		**Semana:36**
Professora:Celene	**SEGUE** Atividade de intensificação da aprendizagem	Turmas: 1° Ano
Componente Curricular: Língua Portuguesa	Entrega:Foto/vídeo/ Atividade impressa	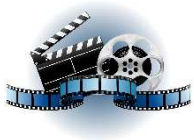
COMPONENTE CURRICULAR: MATEMÁTICA		

LÍNGUA PORTUGUESAS

ATIVIDADE 1- BINGO DA PALAVRA.

Bingo da palabra

G	A	T	O
g	a	t	a

"ERA UMA VEZ O GATO XADREZ

PINTE NOS QUADRADINHOS E ESCREVA AS CORES DOS GATOS DA HISTÓRIA.

Secretaria de Educação
Avenida Prefeito Valdirio Prisco, 193
Jardim Itacolomy
sec@ribeiraopires.sp.gov.br
(11) 4828-9600/ 4825-9270

ATIVIDADE 2-

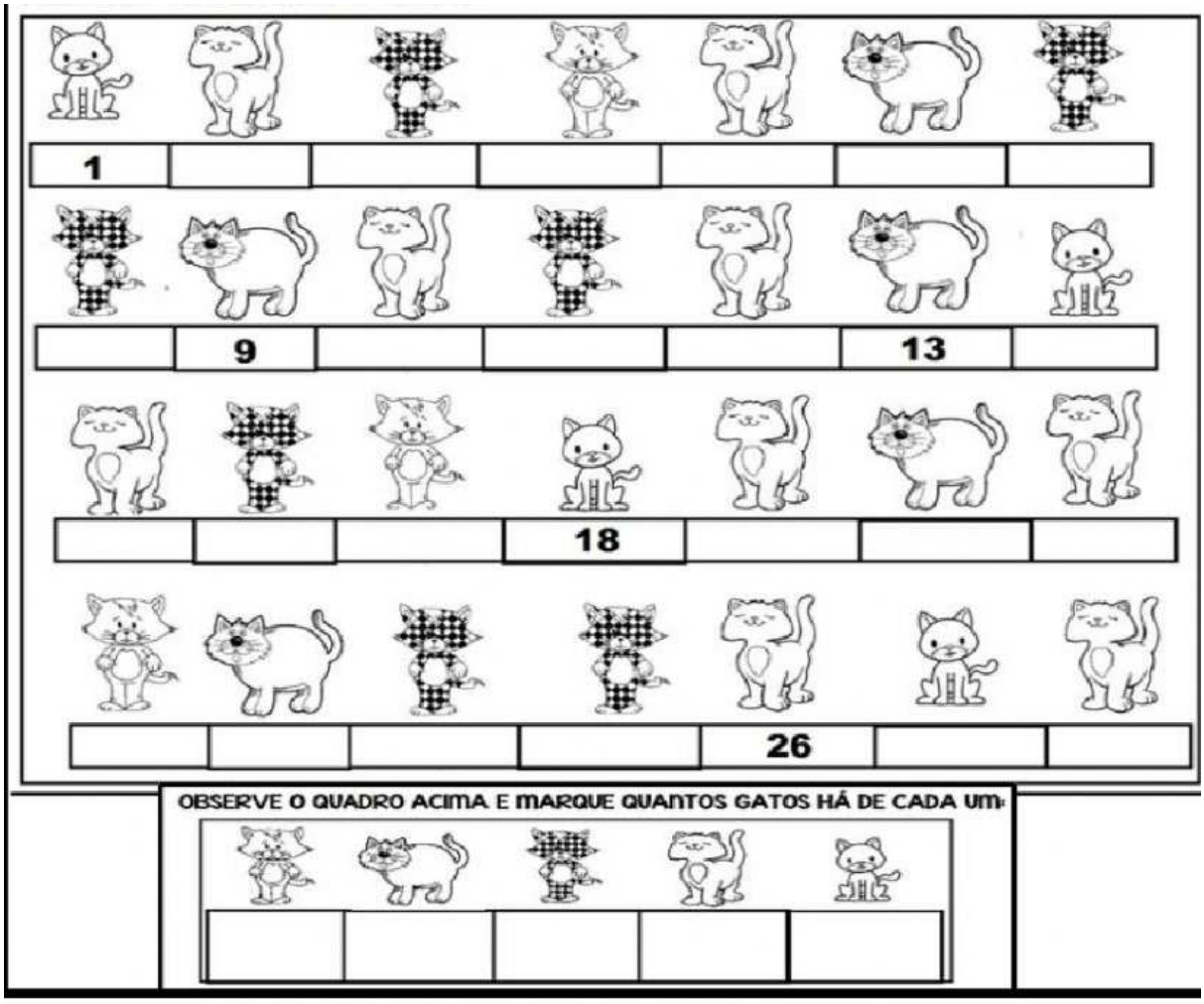

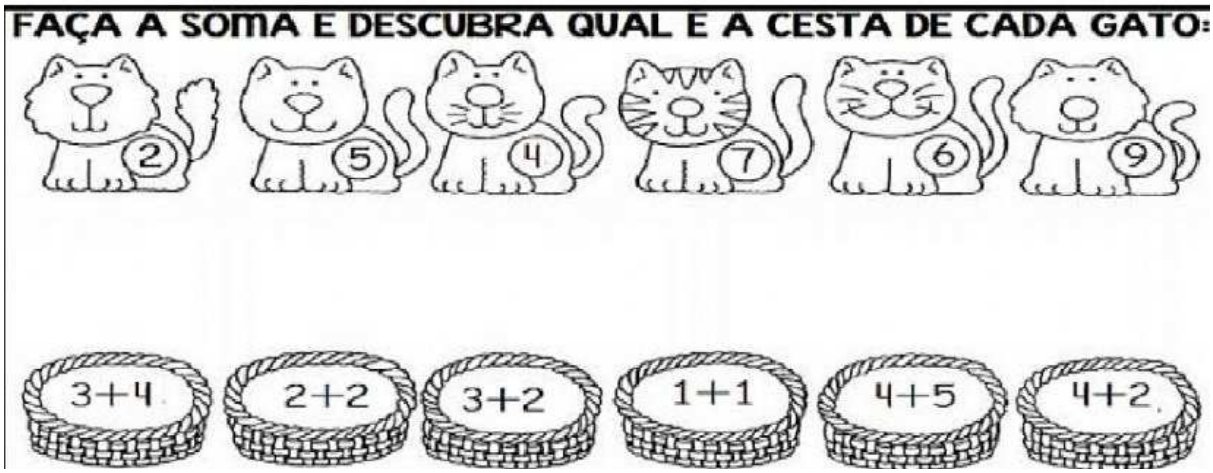

COMPLETE A SEQUENCIA DOS NÚMEROS DEPOIS RESPONDA AS PERGUNTAS ABAIXO.