ESTÂNCIA TURÍSTICA DE RIBEIRÃO PIRES
CONSTRUINDO O FUTURO DA GENTE

Secretaria de Educação
Avenida Prefeito Valdirio Prisco, 193
Jardim Itacolomy
www.ribeiraopires.sp.gov.br
(11) 4828-9600/ 4825-9270

E.M ENG. CARLOS ROHM - UNIDADE I
Rua 1º de Maio, 170 - Jd. Itacolomy - Ribeirão Pires /SP - CEP: 09402-510
Fone: 4828-1187 / e-mail: carlosrohm@yahoo.com.br

Nome do aluno:		**Semana 37**
Professor: Suellen, Caterini, Sheila/Felipe e Ana Carolina	Data: 29/11 a 03/12	Turma: 5º ano A, B, C e D
Componente Curricular: Matemática	Entrega: enviar no Watts ou e-mail da turma.	

Adaptada

Matemática

Quadro Fracionário

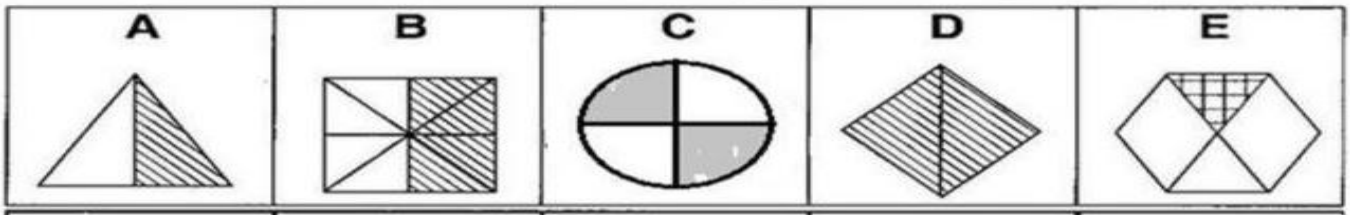

- Preencha os quadros, observando as figuras de acordo com o modelo:

Figura	Partes pintadas	Total das partes	Fração	como se lê
A	1	2	$\frac{1}{2}$	um meio
B				
C				
D				
E				

ESTÂNCIA TURÍSTICA DE RIBEIRÃO PIRES
CONSTRUINDO O FUTURO DA GENTE

E.M ENG. CARLOS ROHM - UNIDADE I
Rua 1º de Maio, 170 - Jd. Itacolomy - Ribeirão Pires /SP - CEP: 09402-510
Fone: 4828-1187 / e-mail: carlosrohm@yahoo.com.br

Secretaria de Educação
Avenida Prefeito Valdirio Prisco, 193
Jardim Itacolomy
sec@ribeiraopires.sp.gov.br
(11) 4828-9600/ 4825-9270

Dê a fração correspondente:

a) 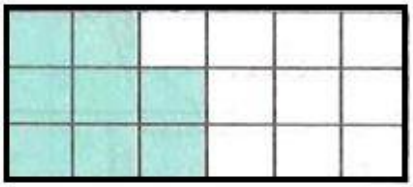 _____

b) 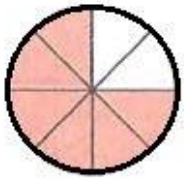 _____

c) 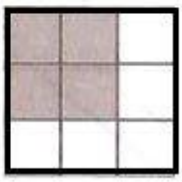 _____

d) 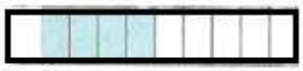 _____

e) 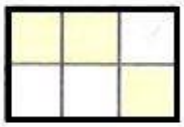 _____

f) 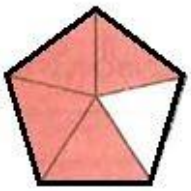 _____

g) 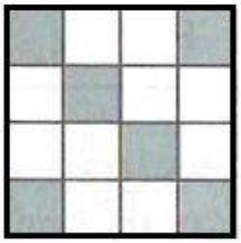 _____

h) 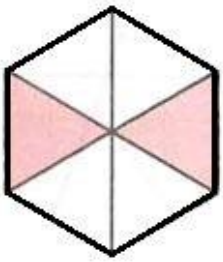 _____

i) 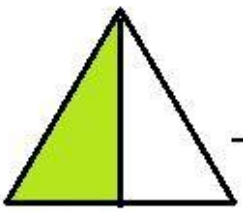 _____

Ótima atividade!!